TOPLAMA İŞLEMİ -2-

Örnekteki gibi elmaları boya verilen toplama işlemlerini yap.

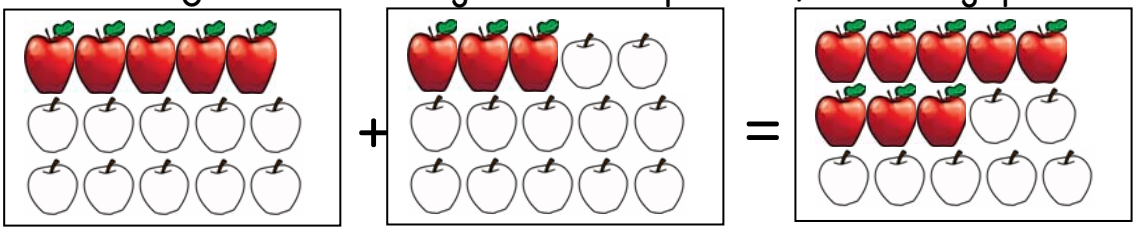

$$\begin{array}{r} 5 \\ +\ 3 \\ \hline 8 \end{array}$$

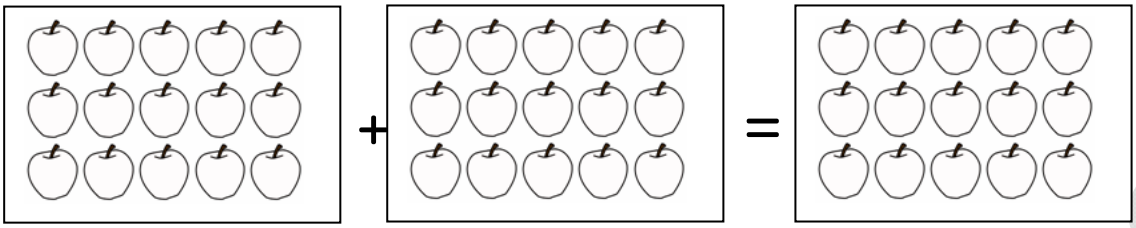

$$\begin{array}{r} 8 \\ +\ 7 \\ \hline \ldots \end{array}$$

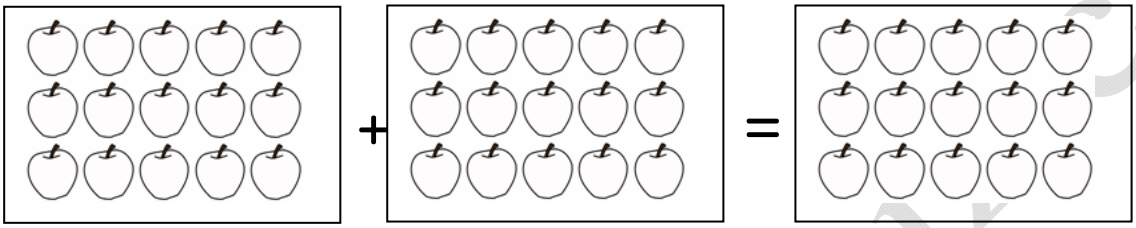

$$\begin{array}{r} 7 \\ +\ 5 \\ \hline \ldots \end{array}$$

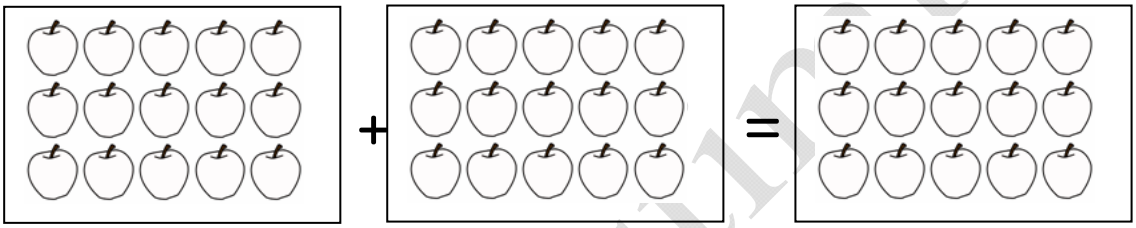

$$\begin{array}{r} 6 \\ +\ 3 \\ \hline \ldots \end{array}$$

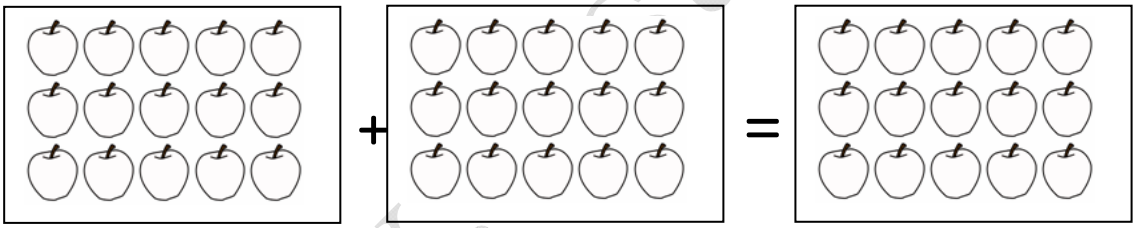

$$\begin{array}{r} 5 \\ +\ 5 \\ \hline \ldots \end{array}$$

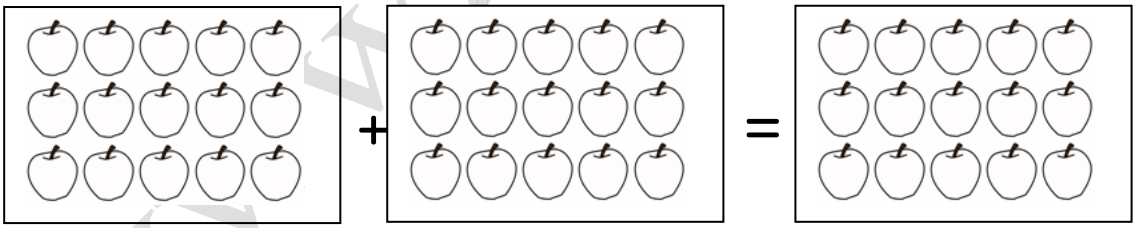

$$\begin{array}{r} 5 \\ +\ 8 \\ \hline \ldots \end{array}$$

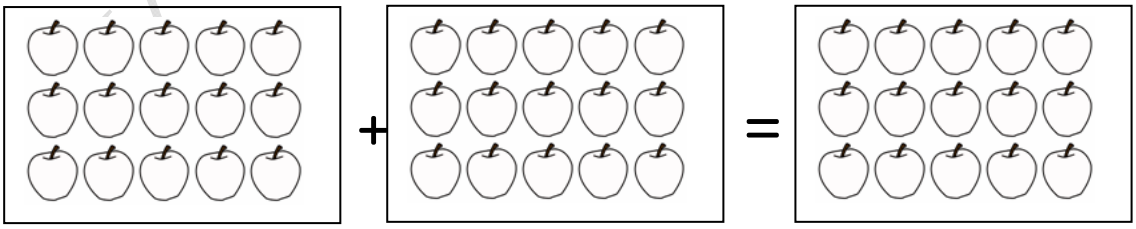

$$\begin{array}{r} 7 \\ +\ 7 \\ \hline \ldots \end{array}$$

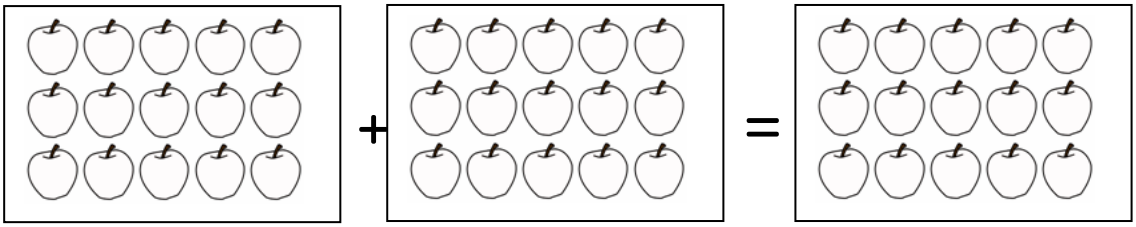

$$\begin{array}{r} 6 \\ +\ 4 \\ \hline \ldots \end{array}$$

www.testimiz.com

Verilmeyen toplananları şekillerden boyayarak bulunuz.

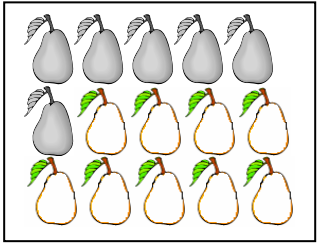 + 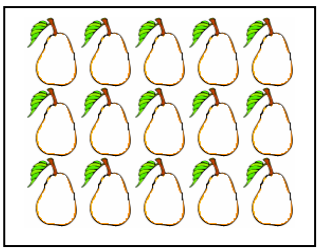 = 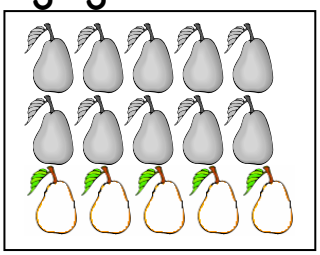

$$\begin{array}{r} 6 \\ +\ .. \\ \hline 10 \end{array}$$

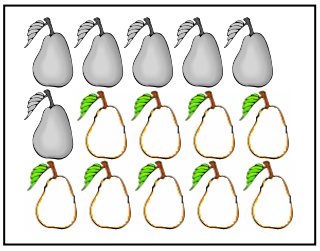 + 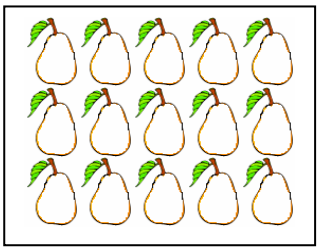 = 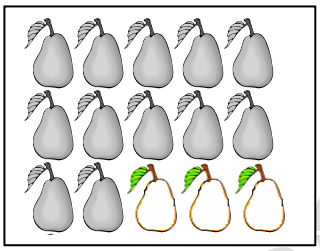

$$\begin{array}{r} 6 \\ +\ .. \\ \hline 12 \end{array}$$

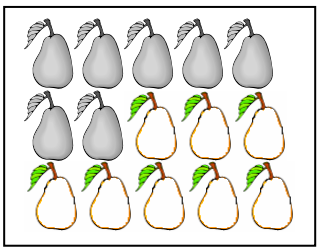 + 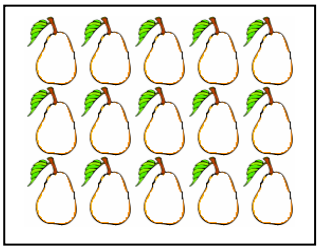 = 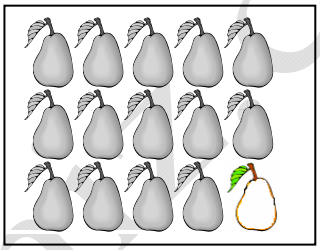

$$\begin{array}{r} 7 \\ +\ .. \\ \hline 14 \end{array}$$

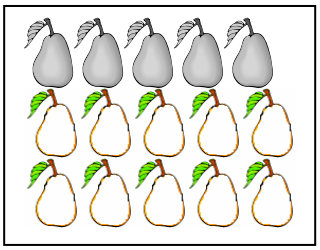 + 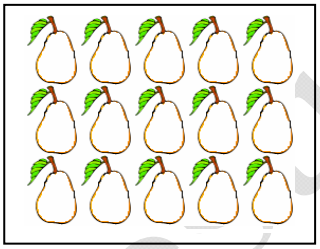 = 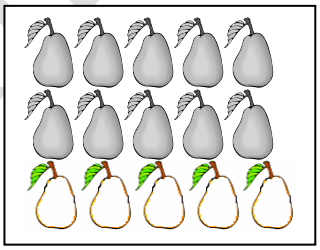

$$\begin{array}{r} 5 \\ +\ .. \\ \hline 10 \end{array}$$

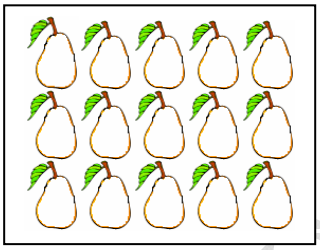 + 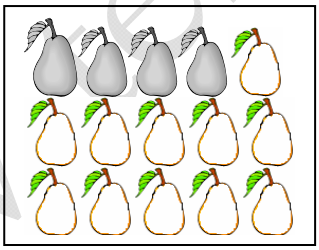 = 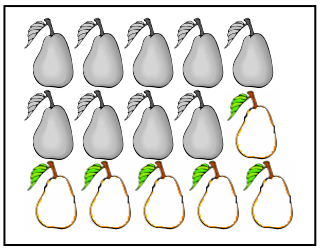

$$\begin{array}{r} \ldots \\ +\ 4 \\ \hline 9 \end{array}$$

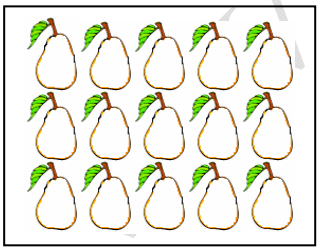 + 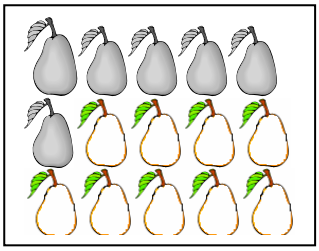 = 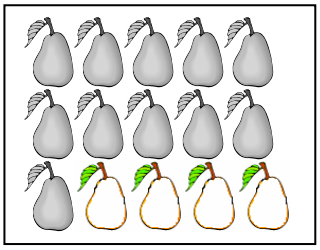

$$\begin{array}{r} \ldots \\ +\ 6 \\ \hline 11 \end{array}$$

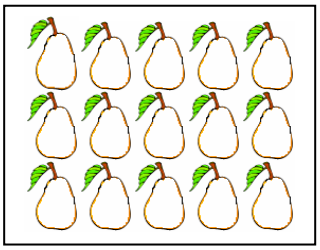 + 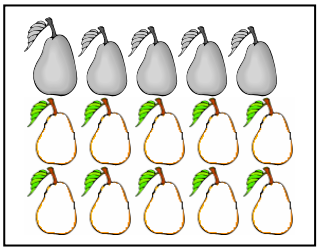 = 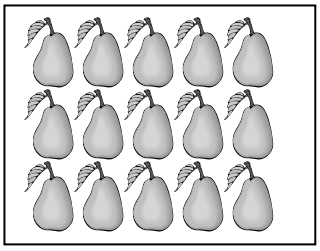

$$\begin{array}{r} \ldots \\ +\ 5 \\ \hline 15 \end{array}$$

www.testimiz.com